Prénom : ..... Date : .....

7 - 4 (07)	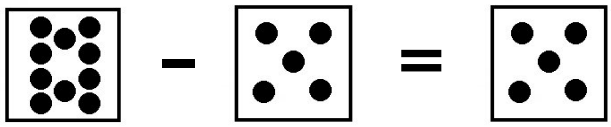 **10 – 5 = 5**

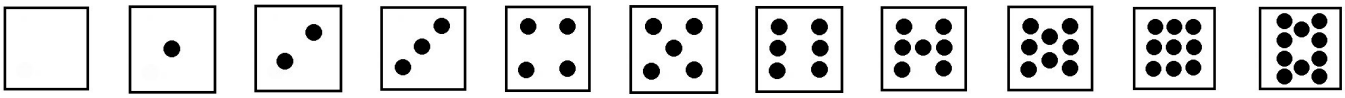

0 1 2 3 4 5 6 7 8 9 10

- Complète et calcule :

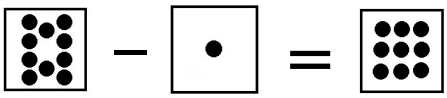 ..... – ..... = ...	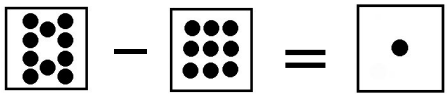 ..... – ..... = ...
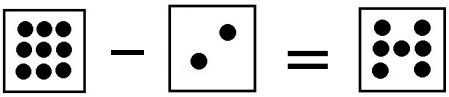 ..... – ..... = ...	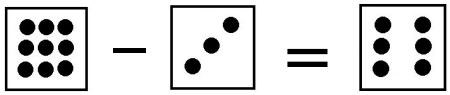 ..... – ..... = ...
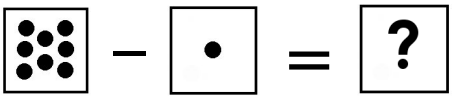 ..... – ..... = ...	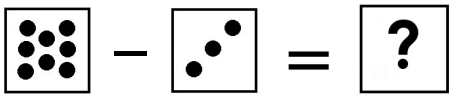 ..... – ..... = ...
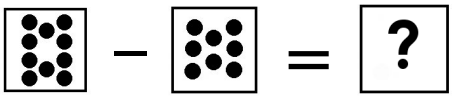 ..... – ..... = ...	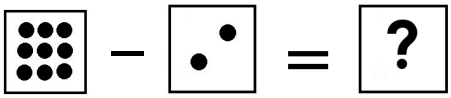 ..... – ..... = ...
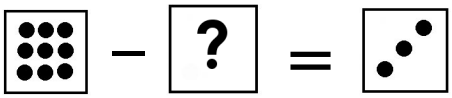 ..... – ..... = ...	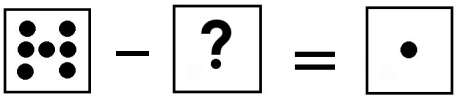 ..... – ..... = ...
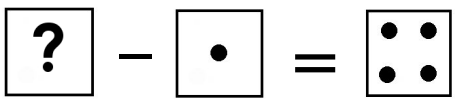 ..... – ..... = ...	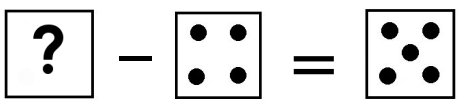 ..... – ..... = ...